# Plotting Quadratic and Cubic Graphs 21 marks

**1.** (a) Complete the table for $y = x^2 - 3x + 1$

| $x$ | –2 | –1 | 0 | 1 | 2 | 3 | 4 |
|---|---|---|---|---|---|---|---|
| $y$ | 11 | | 1 | –1 | | 1 | 5 |

**(2)**

(b) On the grid, draw the graph of $y = x^2 - 3x + 1$

**(2)**

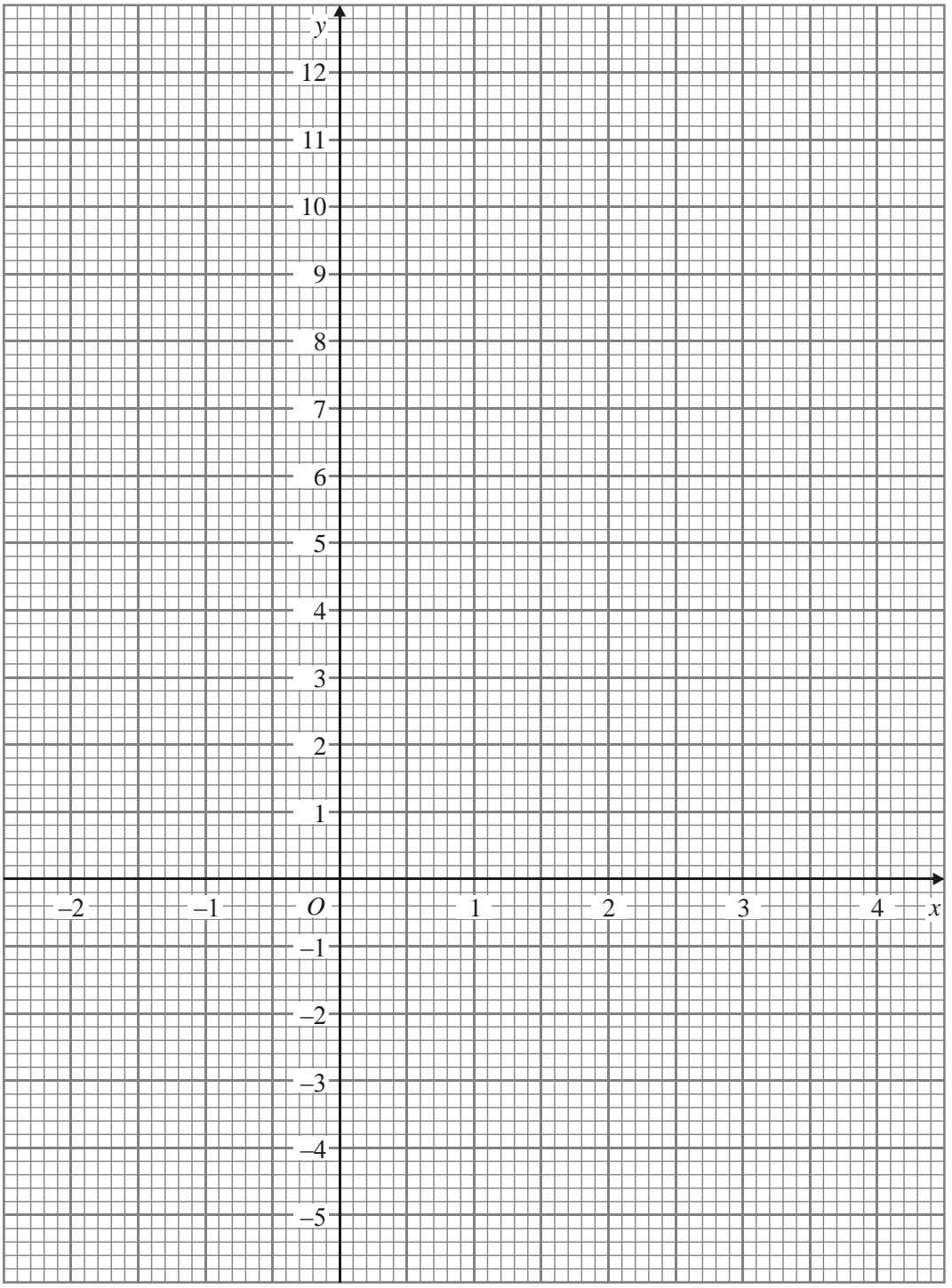

(c) Use your graph to find an estimate for the minimum value of $y$.

$y =$ .....

**(1)**

(d) Use a graphical method to find estimates of the solutions to the equation

$$x^2 - 3x + 1 = 2x - 4$$

$x =$ ..... or $x =$ .....

**(3)**

**(Total 8 marks)**

**2.** (a) Complete the table of values for the graph of $y = 4x(11 - 2x)$

| $x$ | 0 | 1 | 2 | 3 | 4 | 5 | 6 |
|---|---|---|---|---|---|---|---|
| $y$ | 0 | | | 60 | | | –24 |

**(2)**

(b)

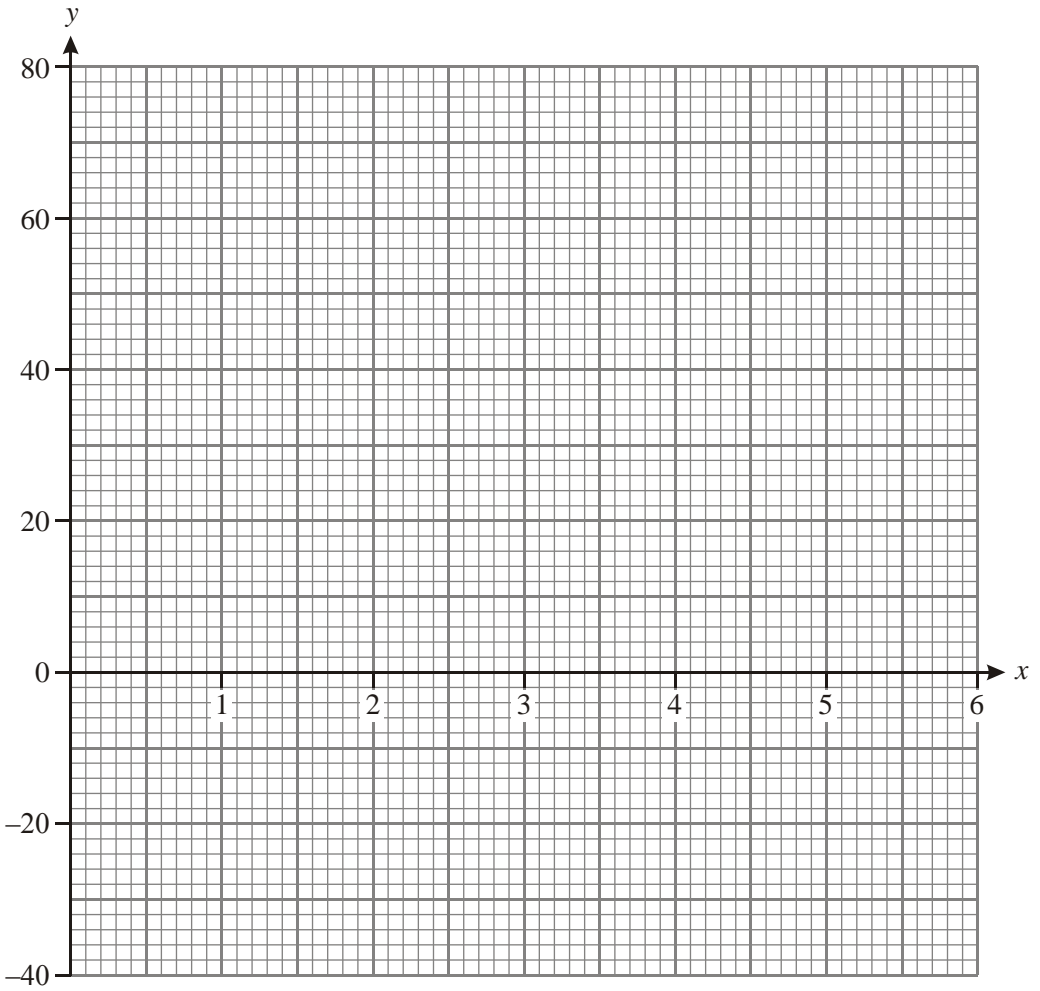

On the grid, draw the graph of $y = 4x(11 - 2x)$

**(2)**

(c) Use your graph to find the maximum value of $y$.

……..

**(1)**
**(Total 5 marks)**

**3.** (a) Complete this table of values for $y = x^3 + x - 2$

| $x$ | –2 | –1 | 0 | 1 | 2 |
|---|---|---|---|---|---|
| $y$ | –12 | | | 0 | |

**(3)**

(b)

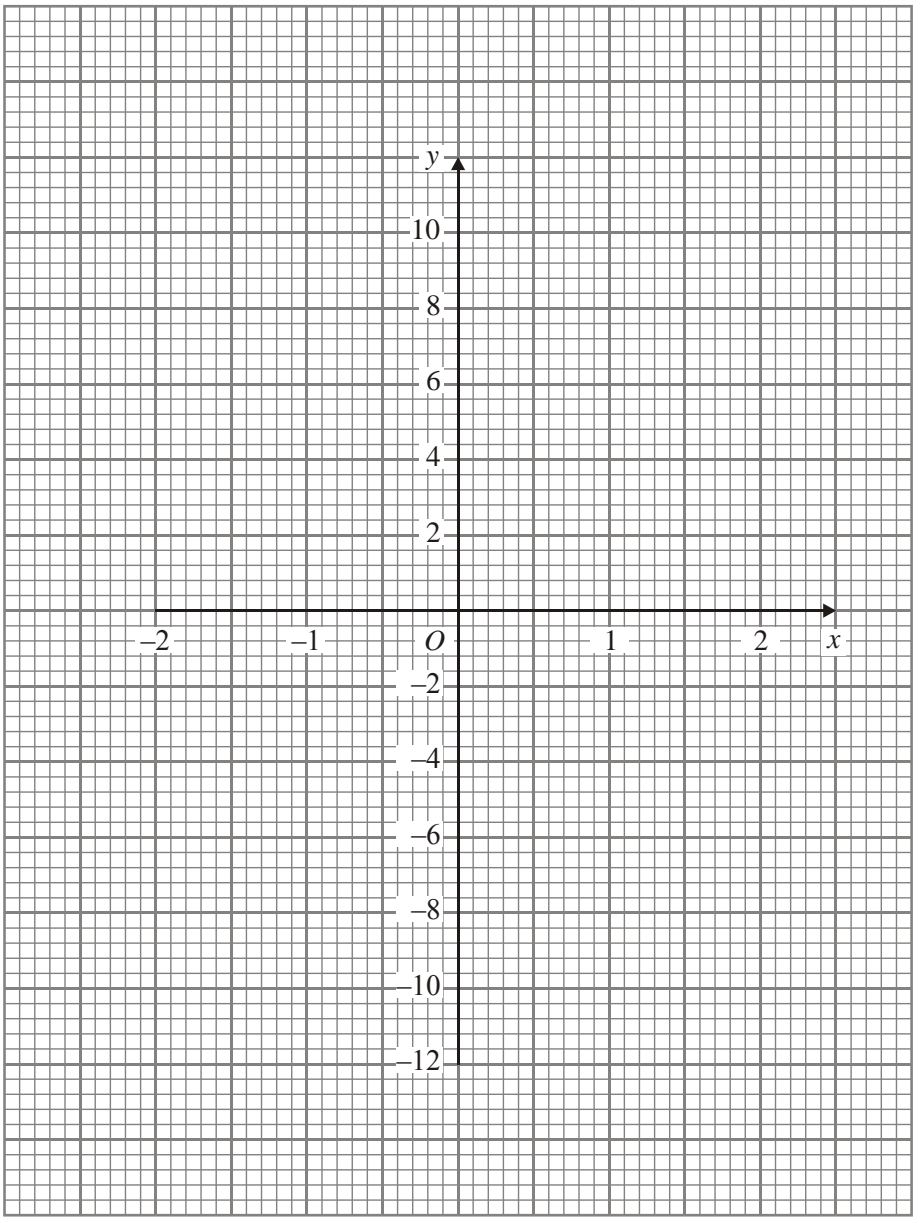

On the grid, draw the graph of $y = x^3 + x - 2$

**(2)**
**(Total 5 marks)**

**4.** (a) Complete the table of values for $y = x^3 - 3x + 1$

| $x$ | –2 | –1.5 | –1 | –0.5 | 0 | 0.5 | 1 | 1.5 | 2 |
|---|---|---|---|---|---|---|---|---|---|
| $y$ | –1 | | 3 | 2.375 | 1 | –0.375 | | –0.125 | 3 |

**(1)**

(b)

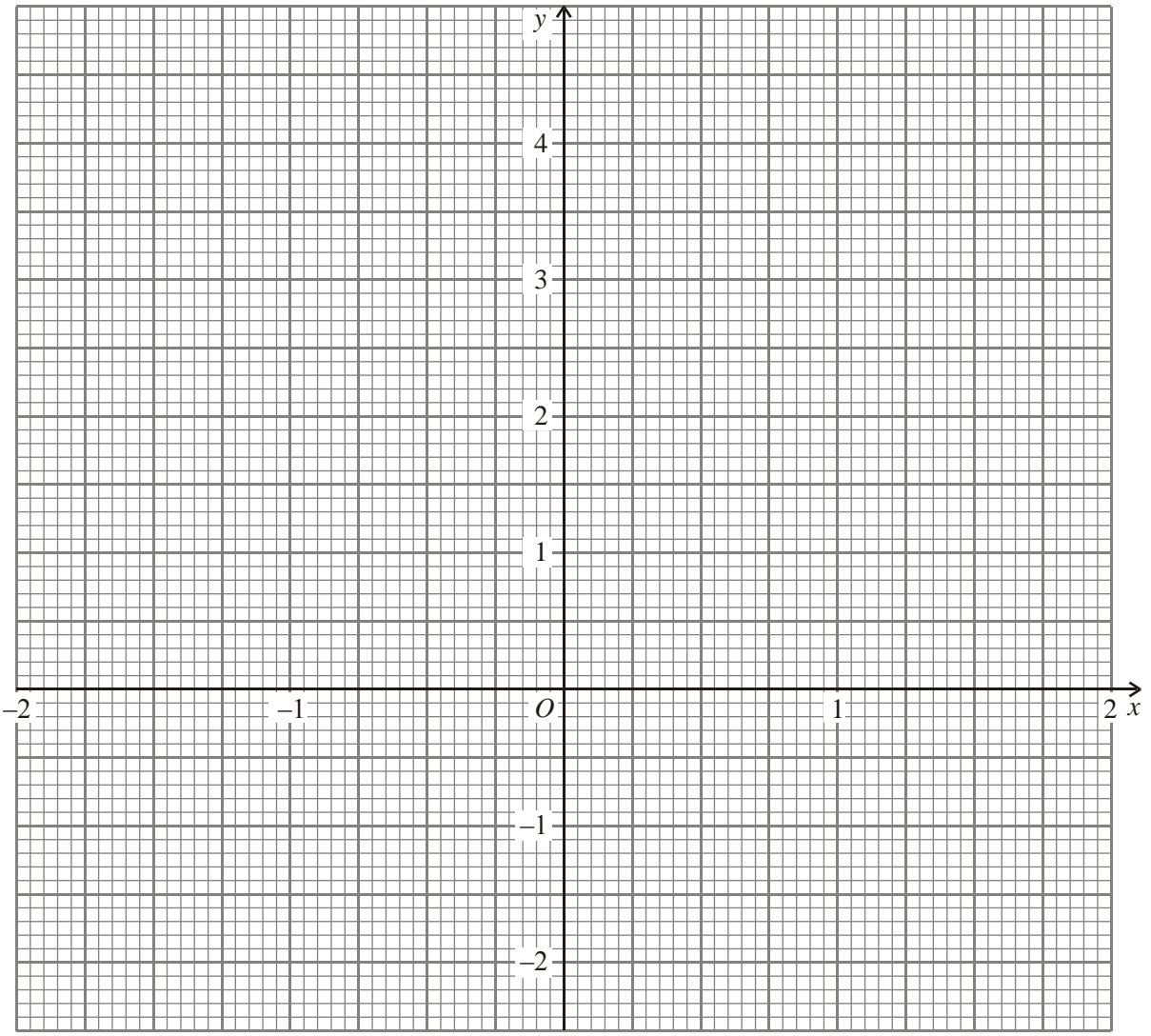

On the grid, draw the graph of $y = x^3 - 3x + 1$ for $-2 \le x \le 2$

**(2)**
**(Total 3 marks)**